OUTDOOR FUN

Class P6 is going to an outing next week.

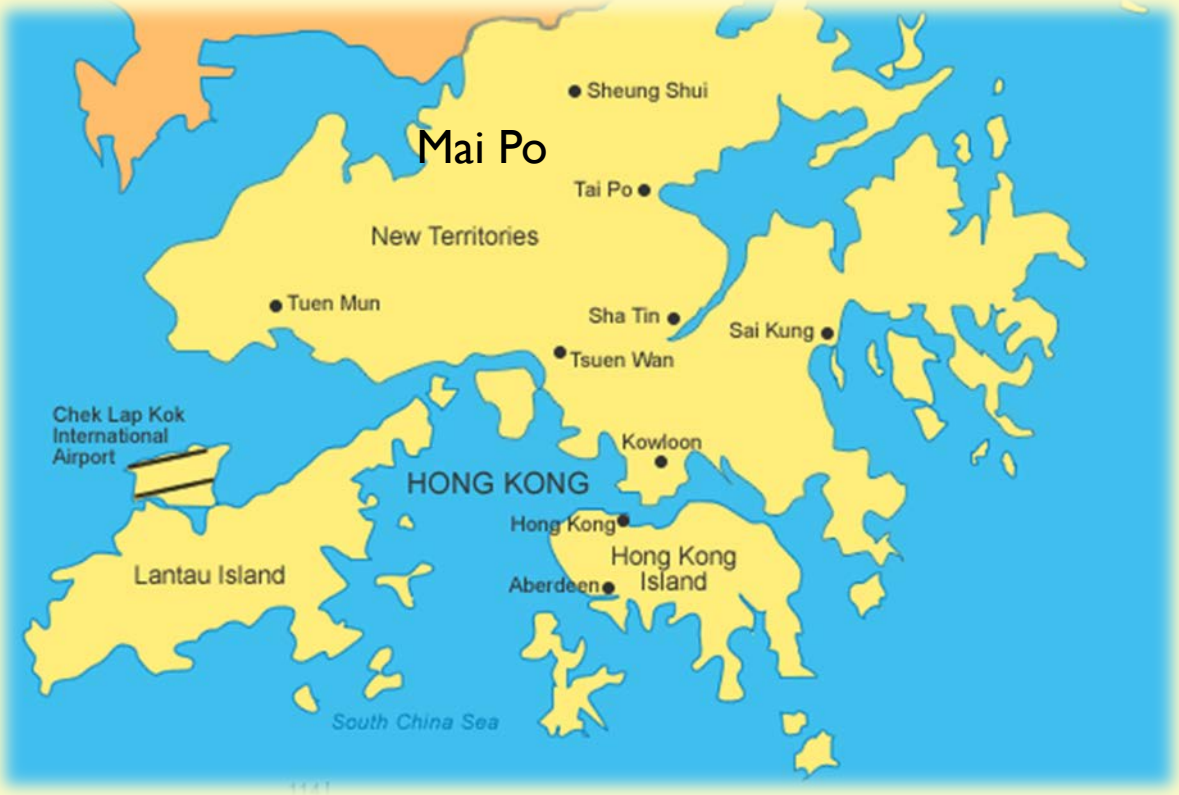

Export from Google Maps

Where will they go?

They will go to Mai Po, Sai Kung and Lantau Island.

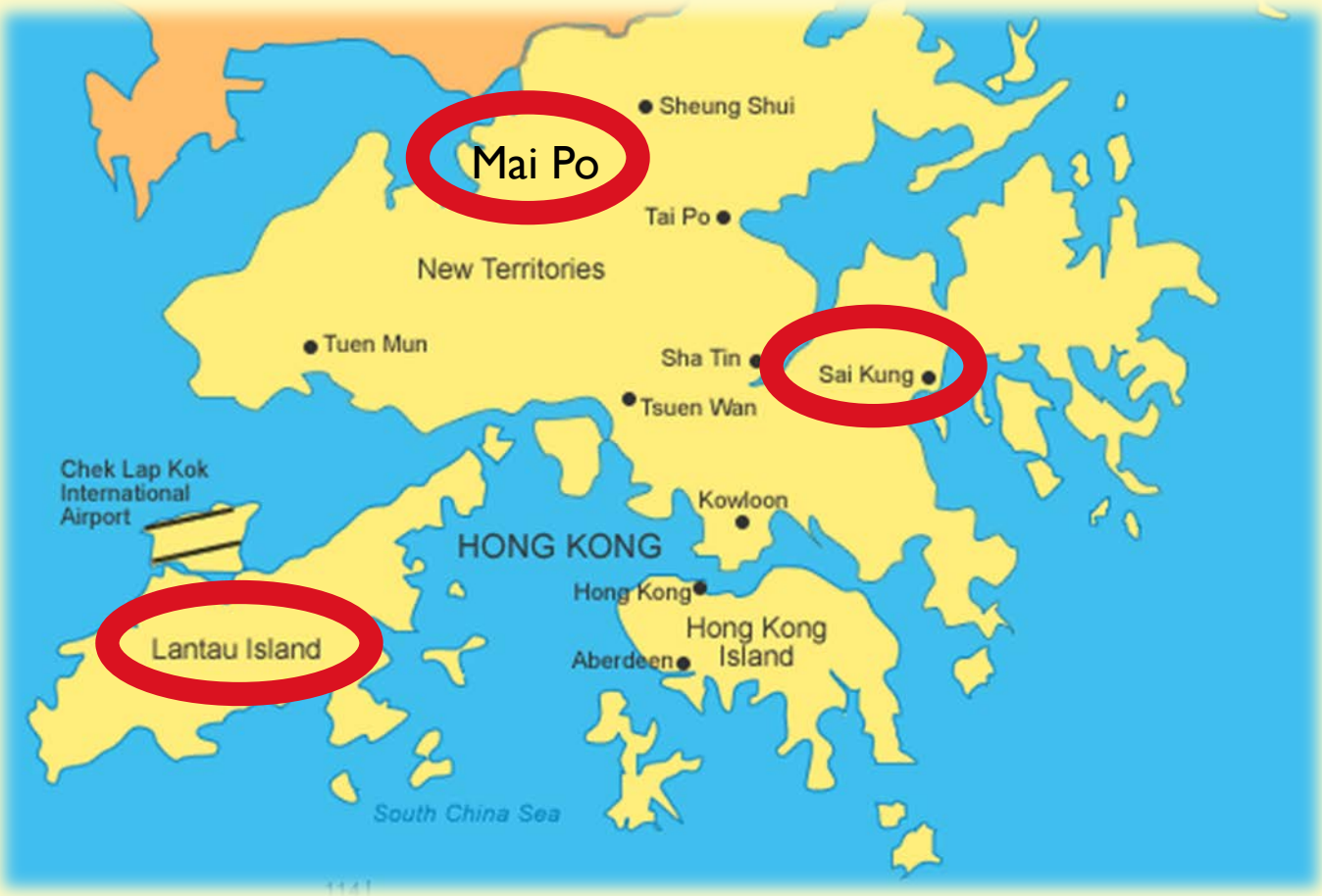

Export from Google Maps

Situation:

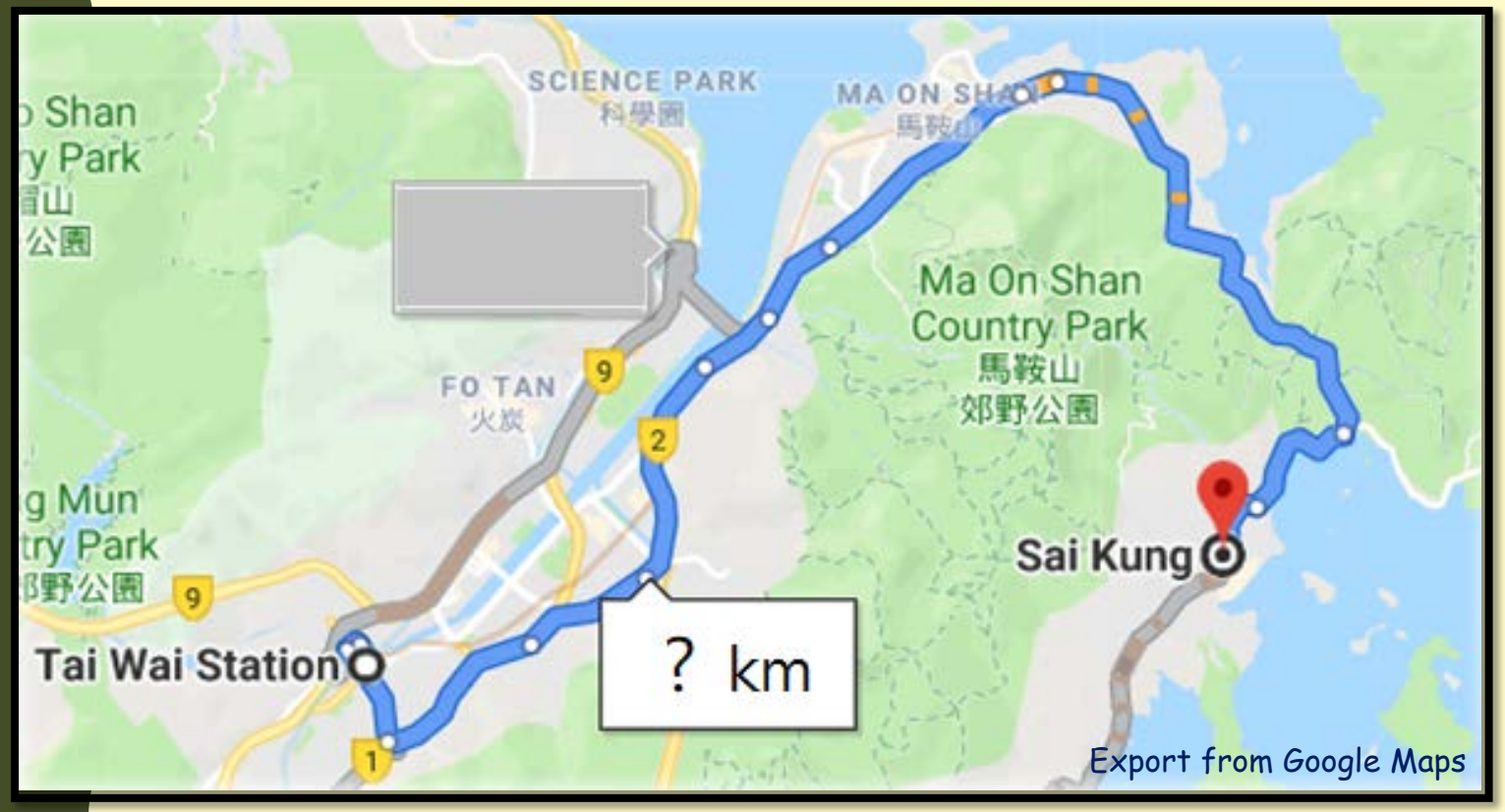

The driver doesn't know how far it is from Tai Wai Station to Sai Kung.

How far is it from Tai Wai Station to Sai Kung?

How far is it?

How far?

? km

Coach

Demonstration:

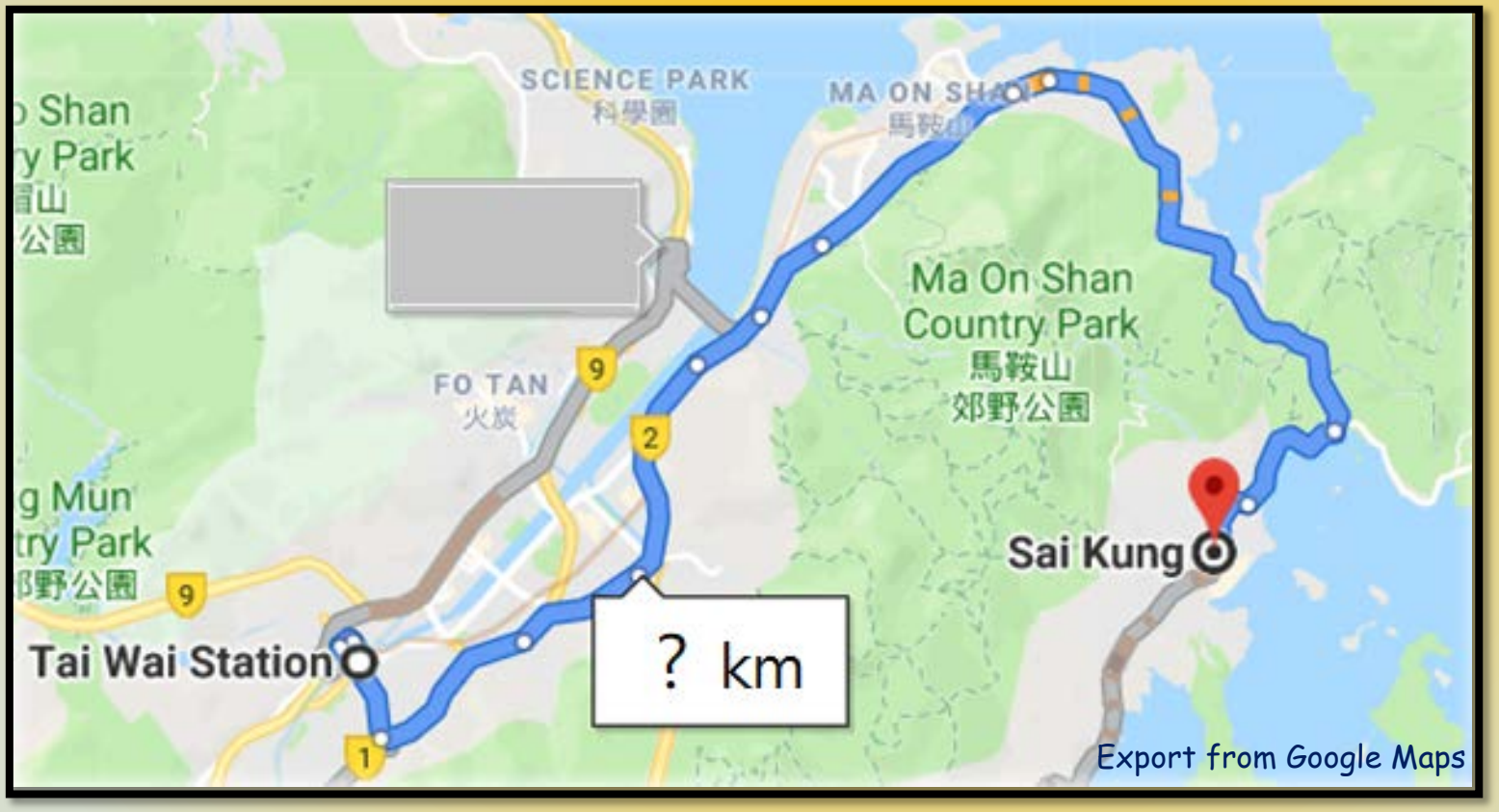

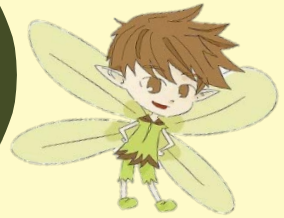

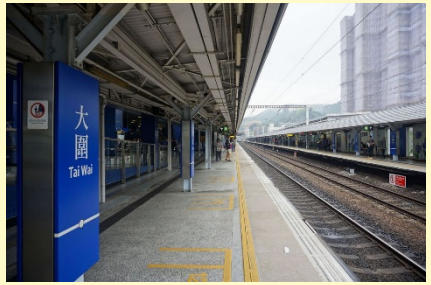

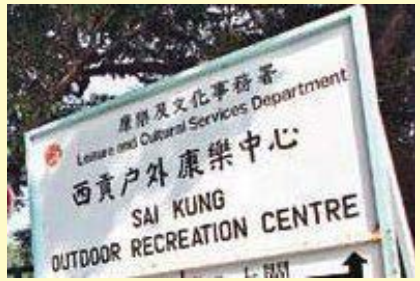

Check **how far** it is from Tai Wai Station to Sai Kung on the google map.

Coach: How far is it from Tai Wai Station to Sai Kung ?

Driver: It is 21.3 km from Tai Wai Station to Sai Kung.

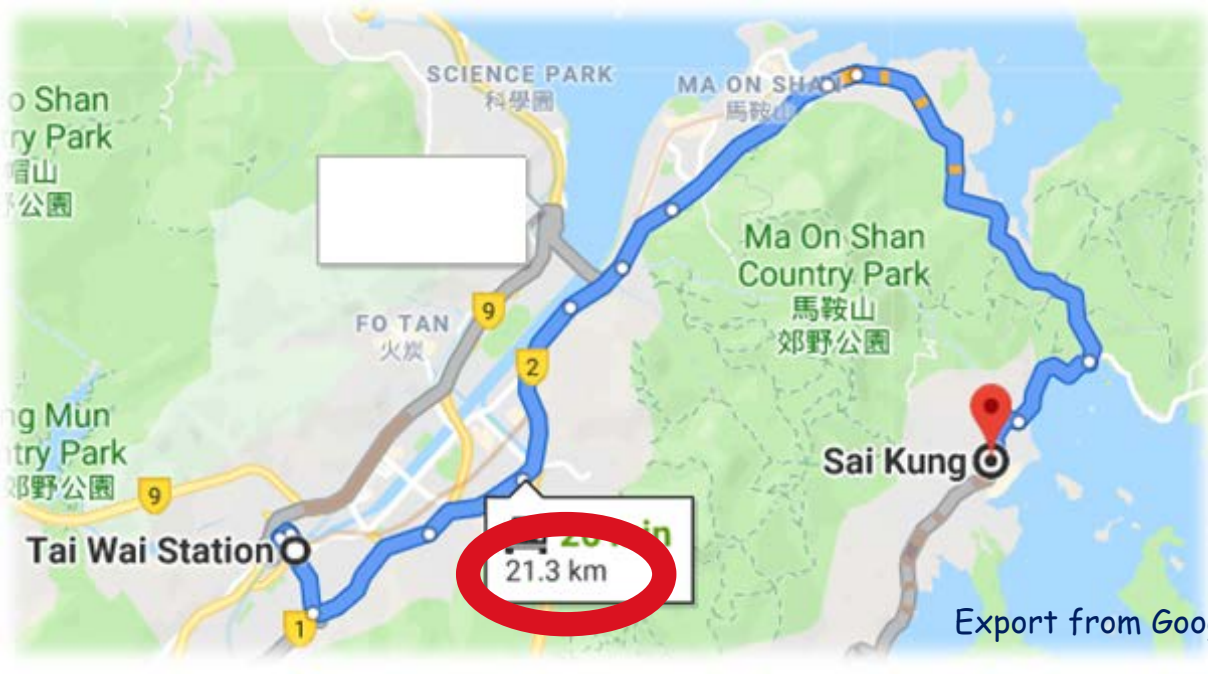

Export from Google Maps

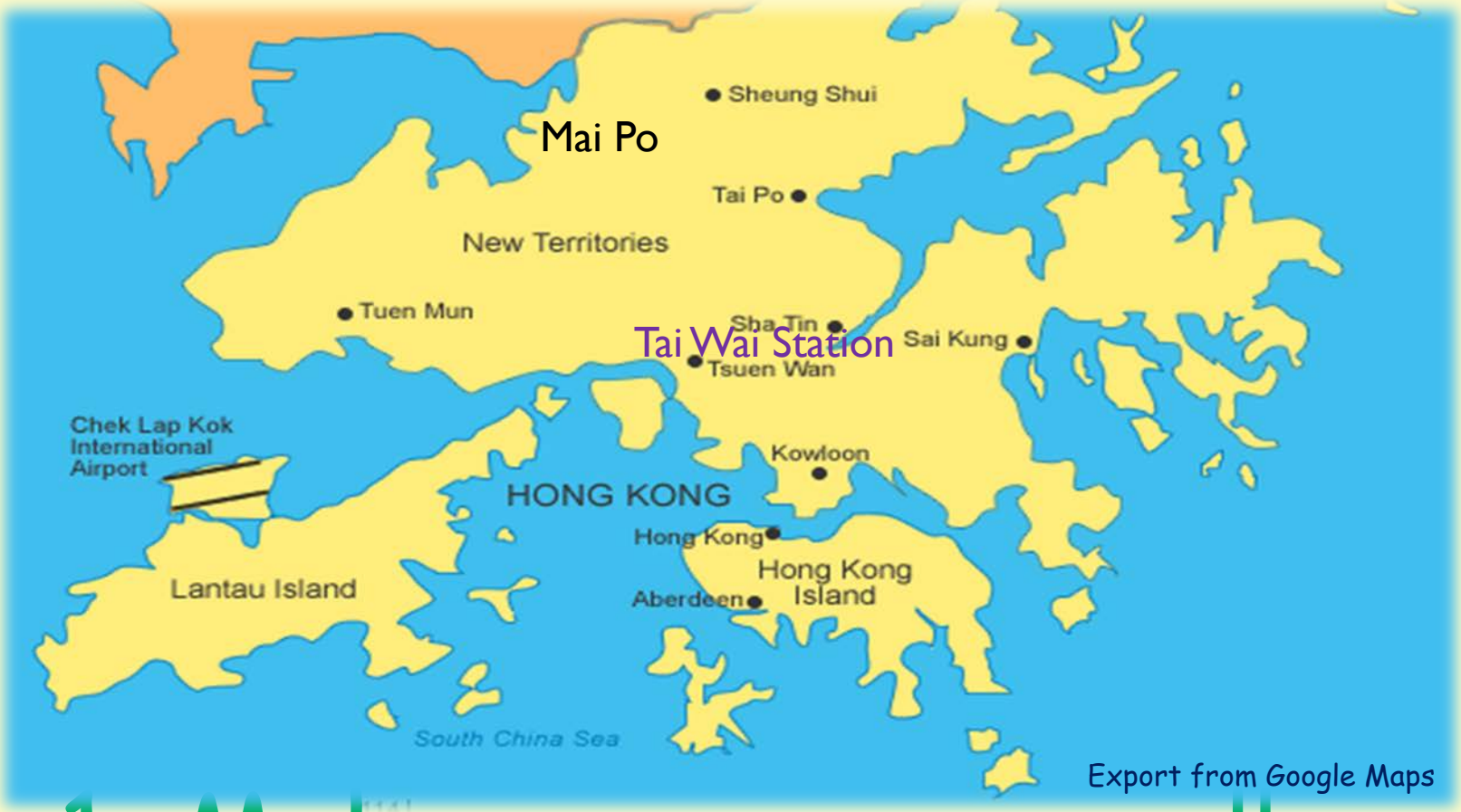

Export from Google Maps

Task 1:

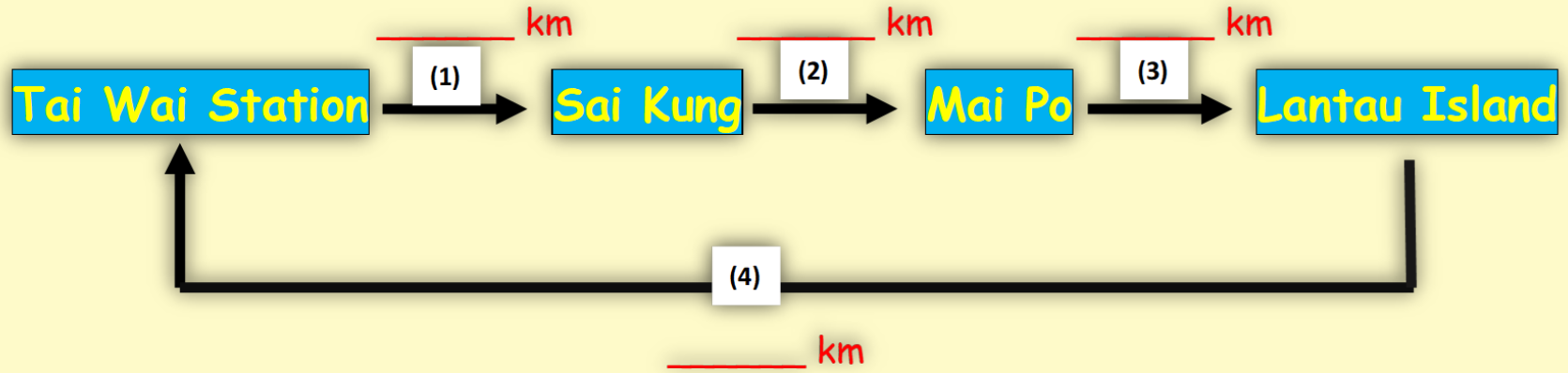

Make some guesses!!

Task 2:

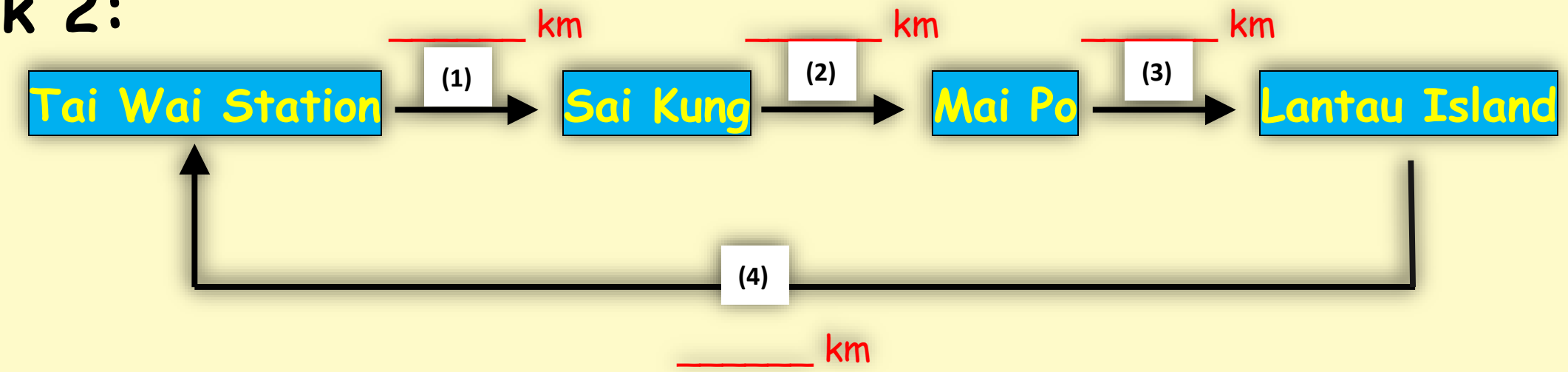

< Route 2 >

Check **how far** it is from Sai Kung to Mai Po.

< Route 3 >

Check **how far** it is from Mai Po to Lantau Island.

< Route 4 >

Check **how far** it is from Lantau Island to Tai Wai Station.

Coach: How far is it from _____ to _____ ?

Driver: It is ____km from _____ to _____.

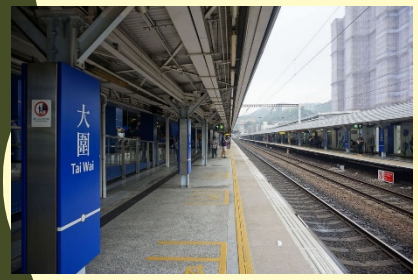

Tai Wai Station

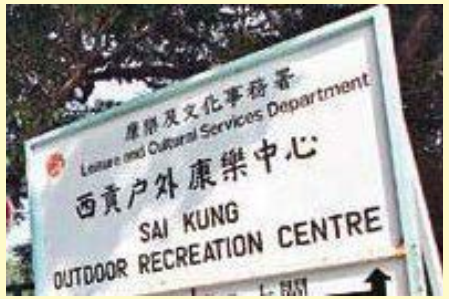

Sai Kung

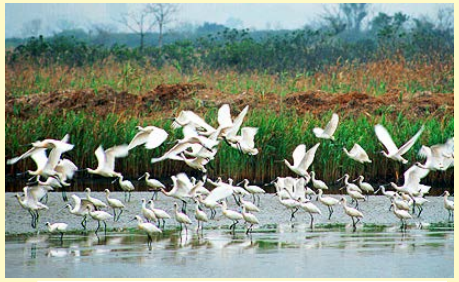

Mai Po

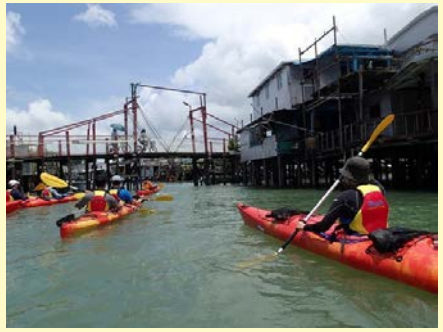

Lantau Island

Task 3

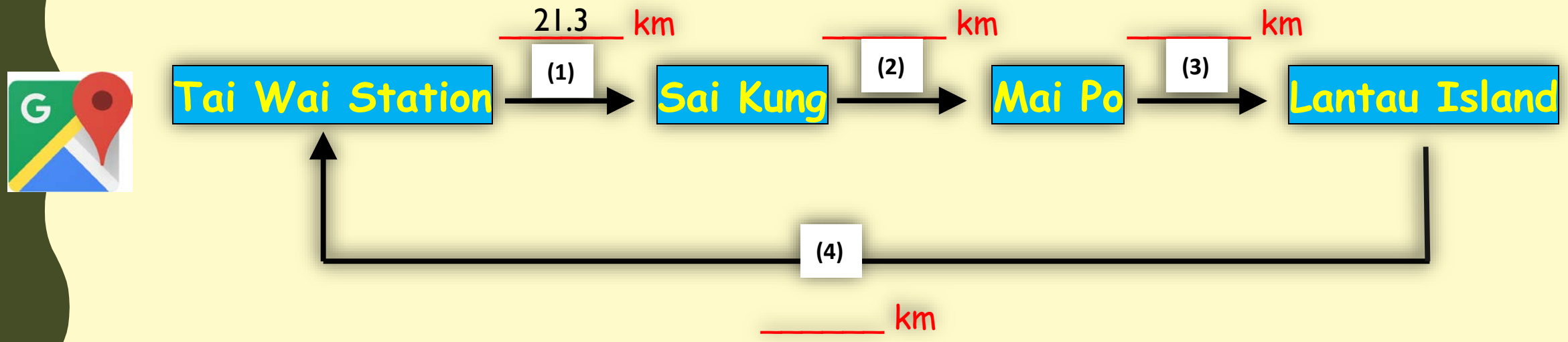

(a): Finish worksheet.

Question:	How far	is	it		from	_____	to	_____	?
Answer:		It	is	_____km	from	_____	to	_____	.

Task 3

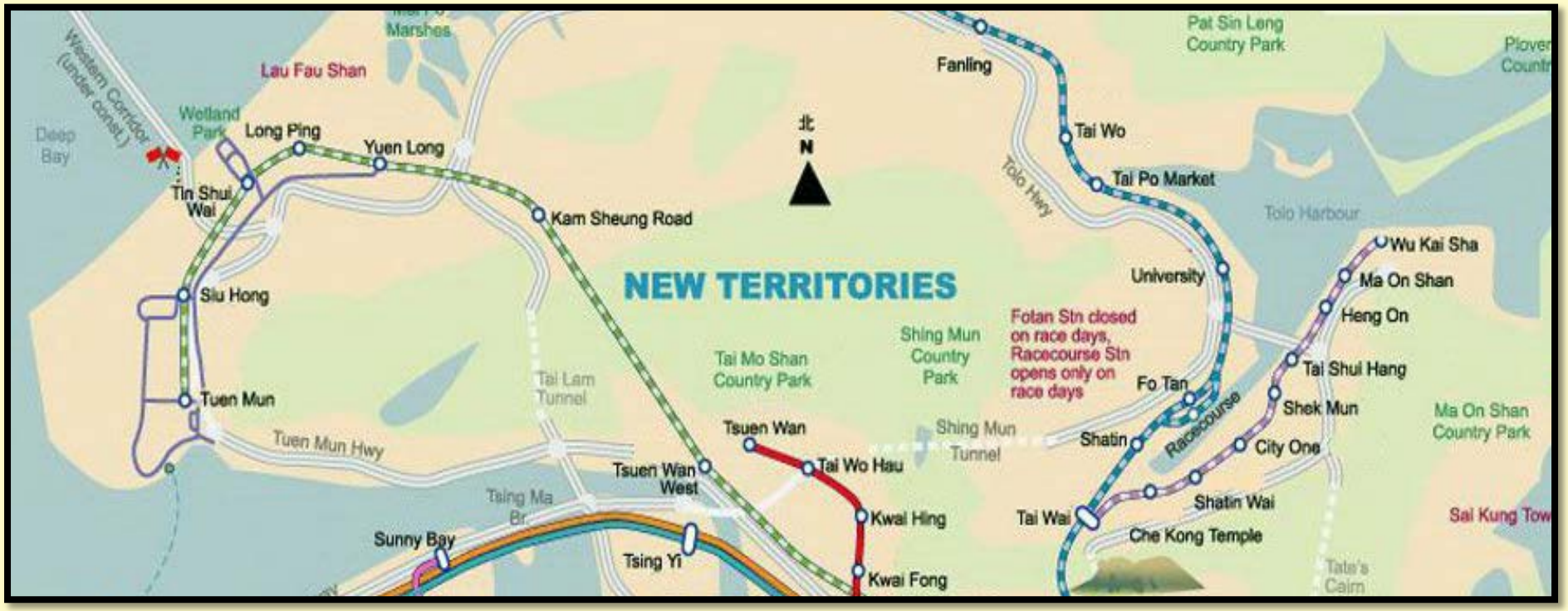

(b): Circle two places on the map. Use google map to find the distance. Complete the question and answer below.

Export from Google Maps

Question:									
Answer:									

Pair check

Conclusion

How far	is	it		from	_____	to	_____	?
	It	is	_____km	from	_____	to	_____	.

Next lesson…

Class P6 will meet at 9 o'clock in the morning.

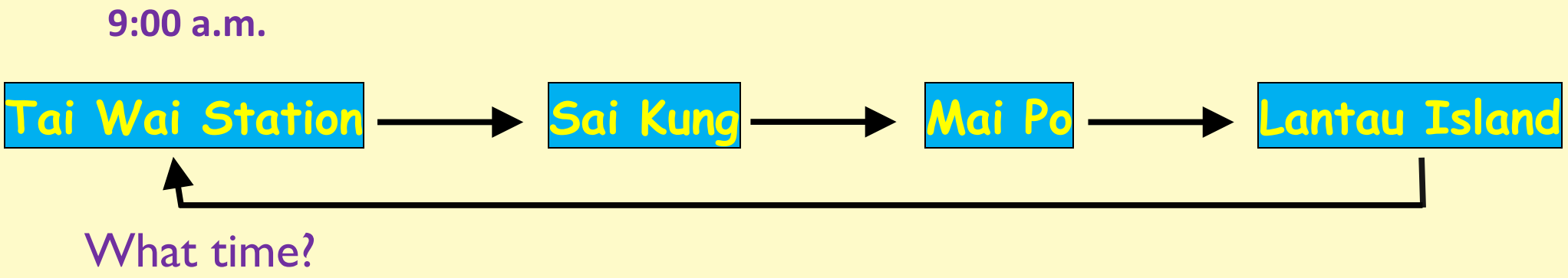

What time will they come back?

Thank you!

What time will we come back?

Coach